Name: _____ Date: _____ Period: _____

# ANSWER SHEET FOR SUPPLY CURVE LEARNING STATIONS

| Non-price Determinant of Supply (what is causing the change in supply) | Is the supply Increasing / Decreasing | Is the supply curve shifting Left/Right | Supply Curve (Draw the shift or change in the supply curve on the graph) |
|---|---|---|---|
| 1. | | | 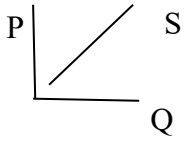  |
| 2. | | | 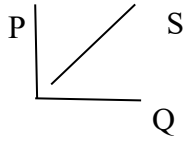  |
| 3. | | | 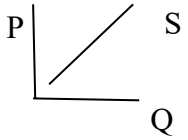  |
| 4. | | | 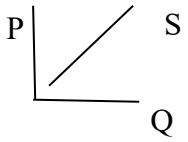  |
| 5. | | | 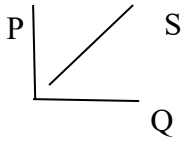  |
| 6. | | | 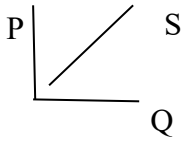  |
| 7. | | | 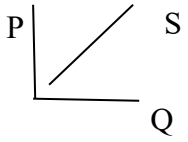  |
| 8. | | | 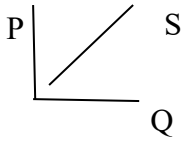  |
| 9. | | | 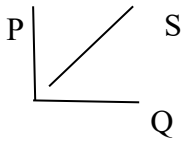  |
| 10. | | | 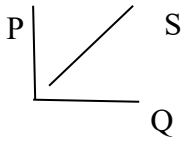  |

GLScott.org

| Non-price Determinant of Supply (what is causing the change in supply) | Is the supply Increasing / Decreasing | Is the supply curve shifting Left/Right | Supply Curve (Draw the shift or change in the supply curve on the graph) |
|---|---|---|---|
| 11. | | | 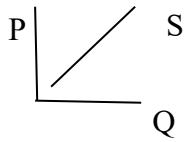 |
| 12. | | | 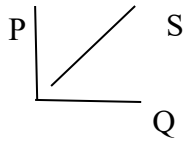 |
| 13. | | | 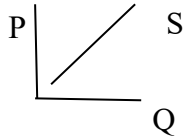 |
| 14. | | | 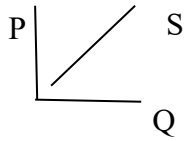 |
| 15. | | | 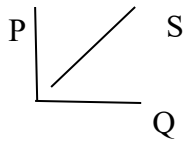 |
| 16. | | | 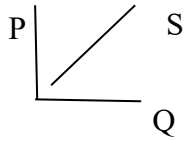 |
| 17. | | | 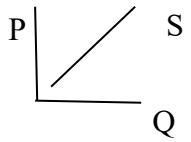 |
| 18. | | | 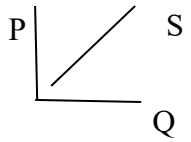 |
| 19. | | | 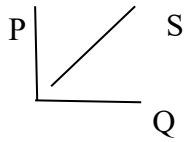 |
| 20. | | | 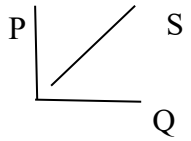 |